Transforming with Tetris — Part II

Name _____

① Describe how the Tetris piece moved from start to move 3. Be very precise in your language.

a)

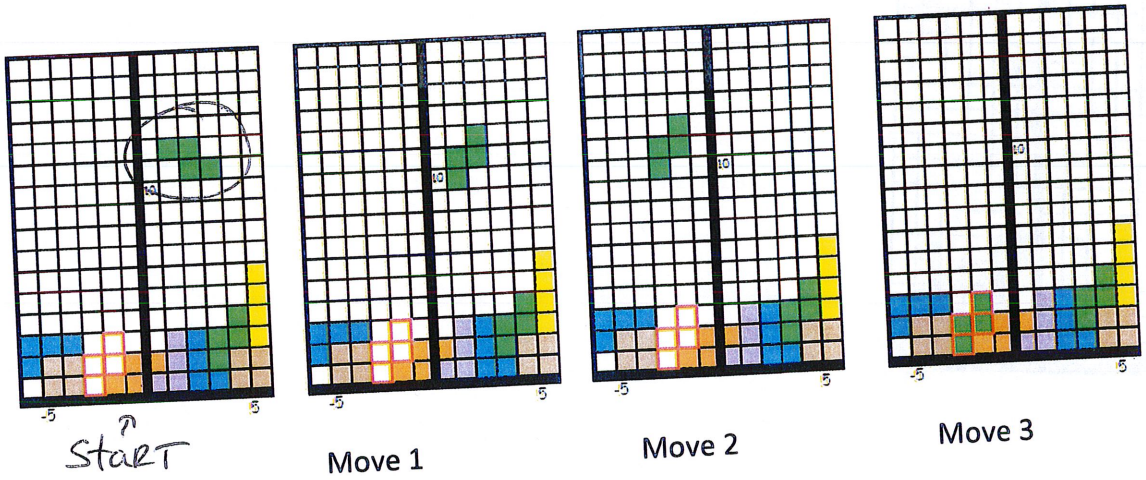

b)

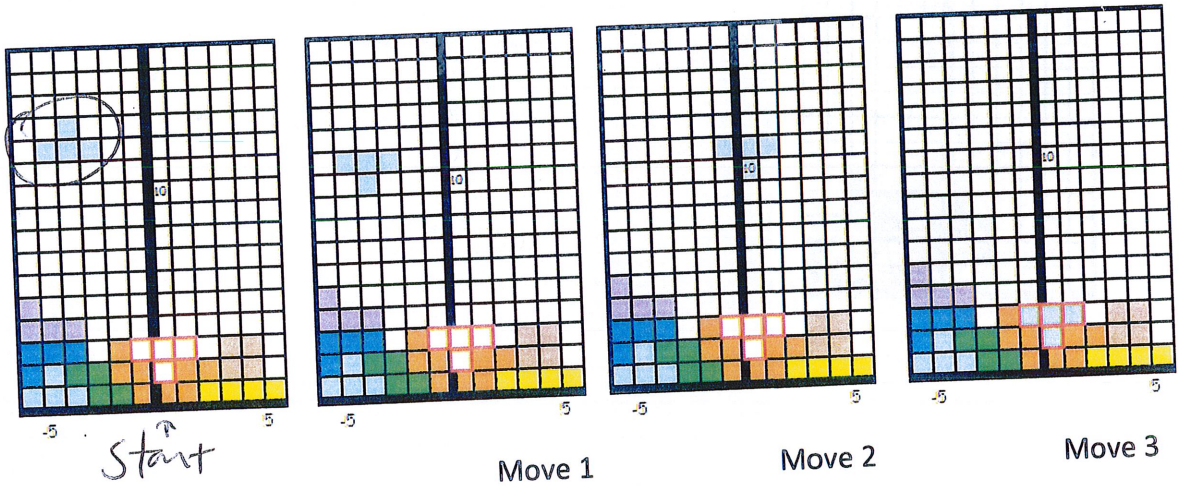

② How many moves would it take to get from the starting position to the end? What moves would have to be made? Be very precise in your language.

a)

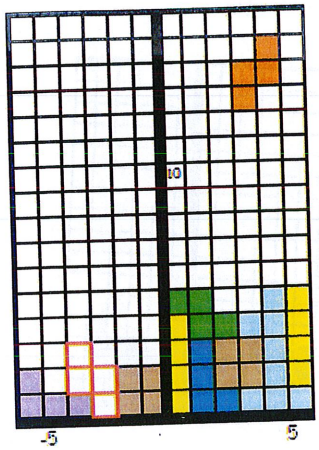

b)

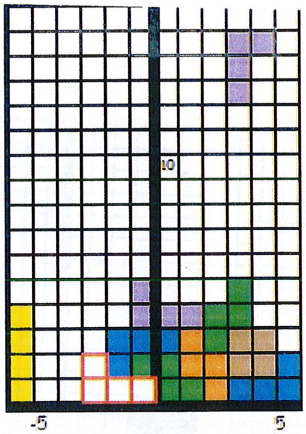